# Number Bonds to 20

Can you find the missing number bond to make 20?

5

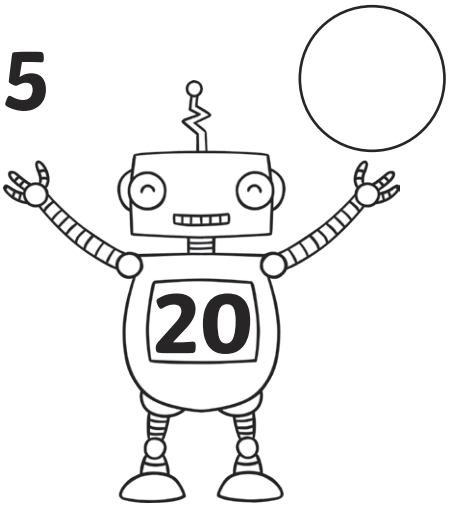


13

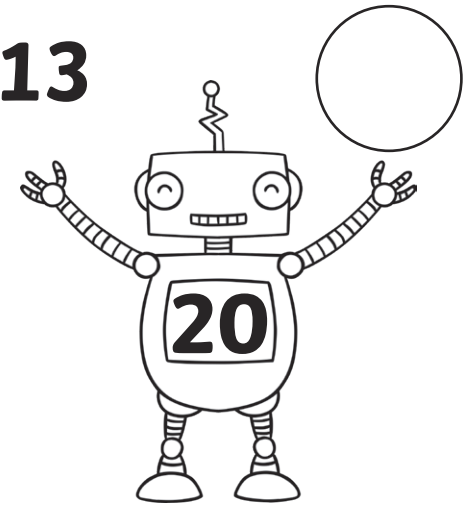


10

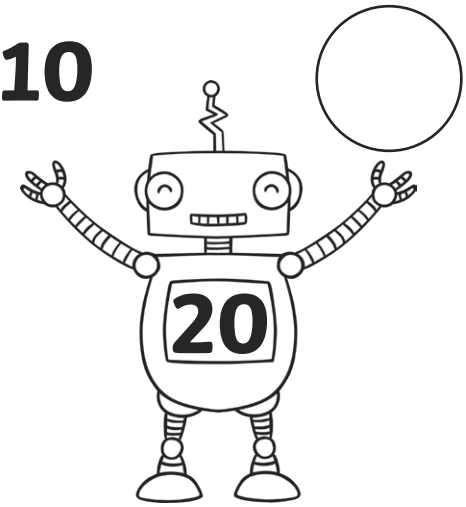


14

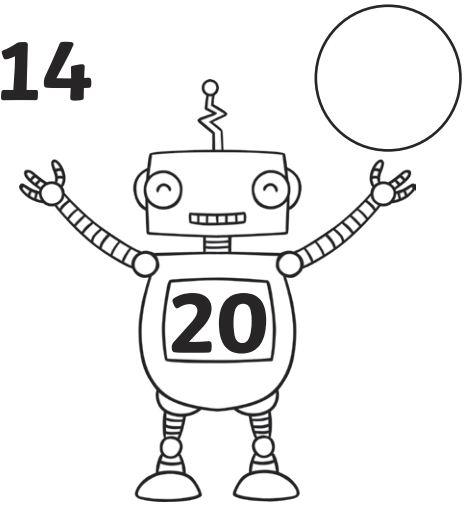


3

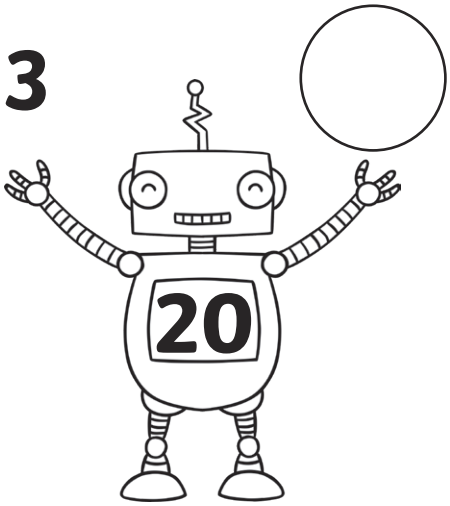


19

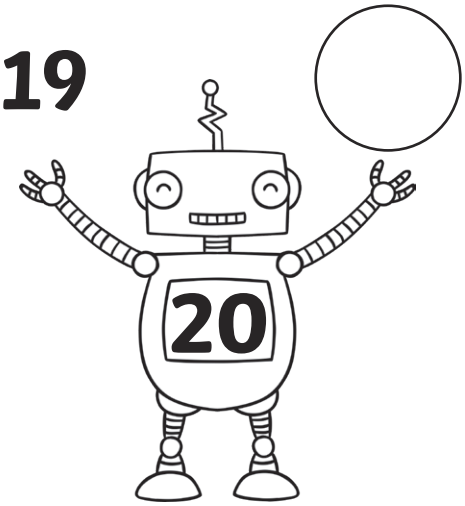


6

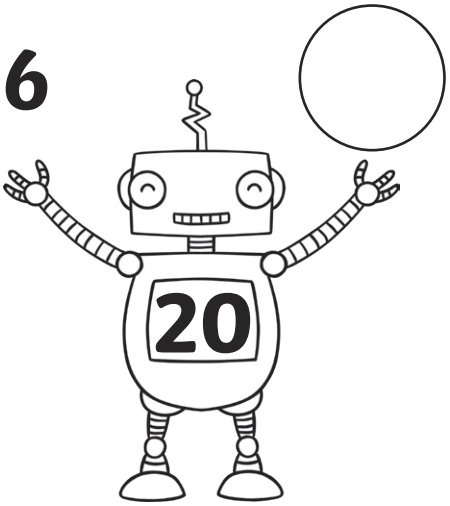


16

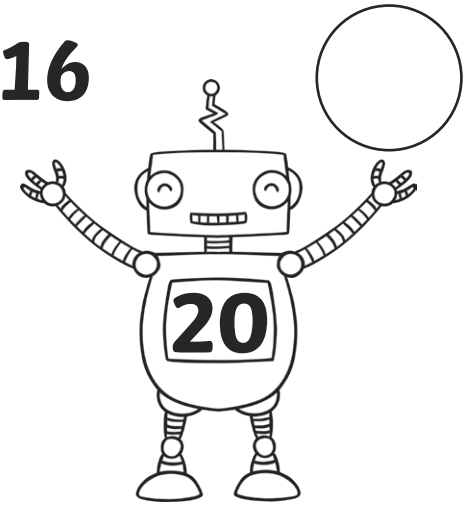


8

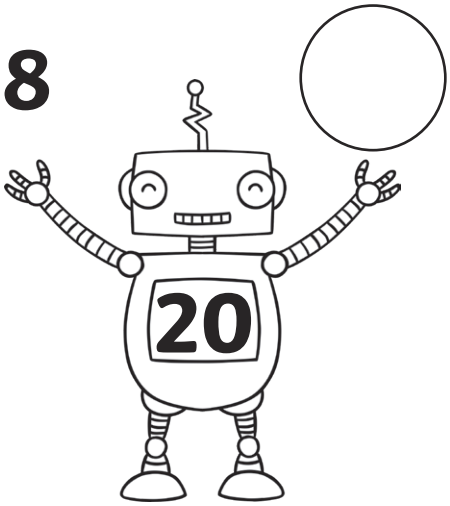

# Number Bonds **Answers**

5 15

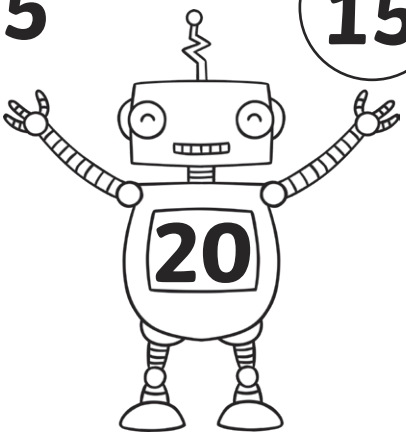


13 7

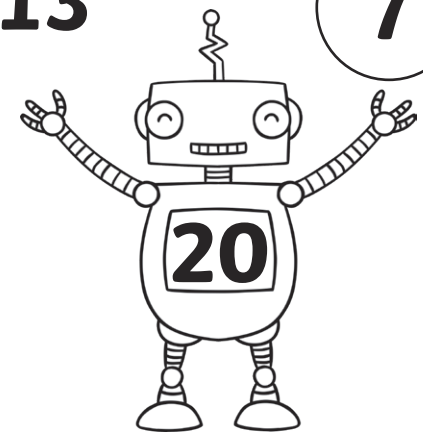


10 10

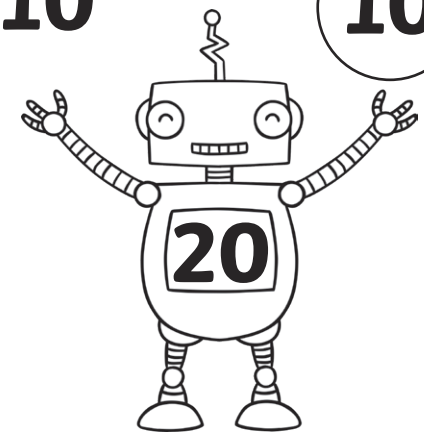


14 6

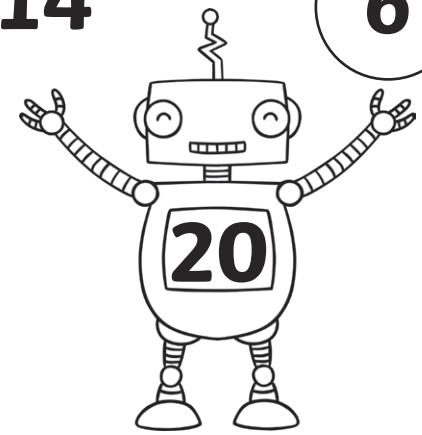


3 17

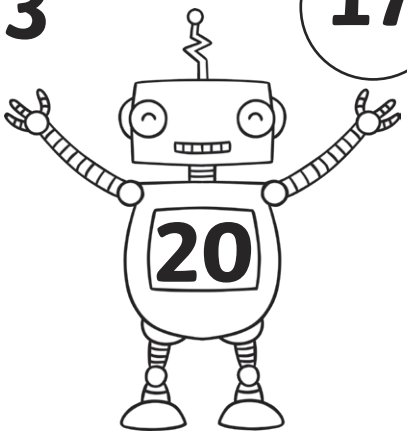


19 1

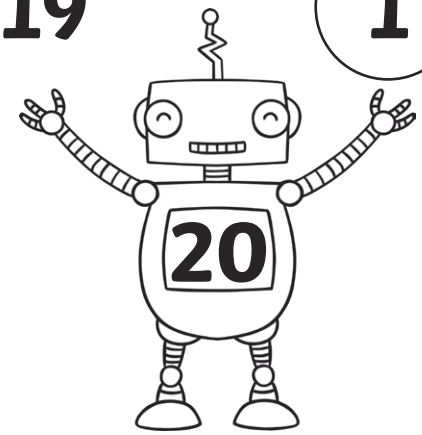


6 14

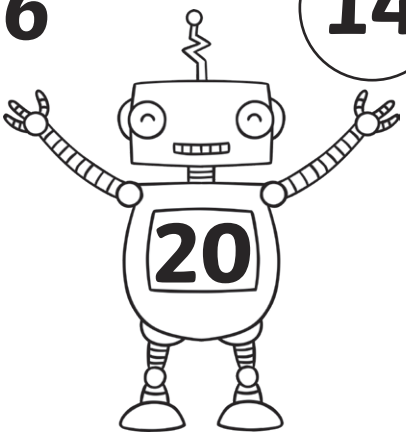


16 4

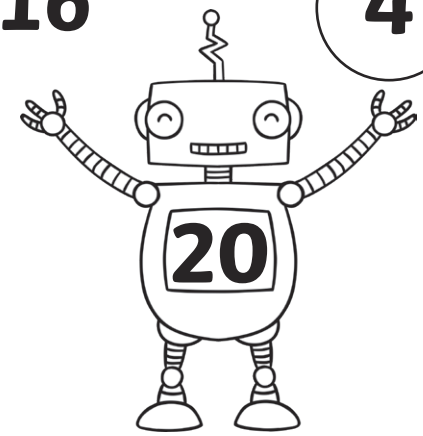


8 12

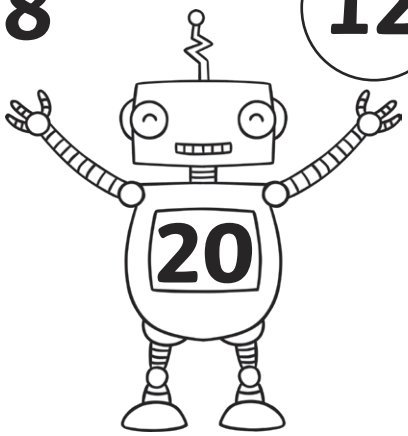